KIRF Progress Check
Year 1
Autumn Term 1

I can read and write numbers to 10 in numerals

Check 1	
Check 2	
Check 3	

Assess it!

/10

Match the numbers to the words.

8	six
2	three
3	eight
6	two
5	five

Write the words as numbers.

a) one ☐

b) ten ☐

c) zero ☐

d) seven ☐

Circle the number five.

1 6 2 5 7

KIRF Progress Check
Year 1
Autumn Term 2

I know number bonds to 10

Check 1	
Check 2	
Check 3	

Assess it!

/10

Match the tens frame with the number sentence.

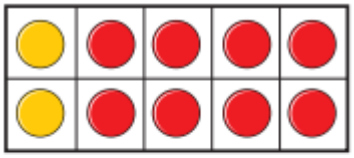

3 + 7 = 10

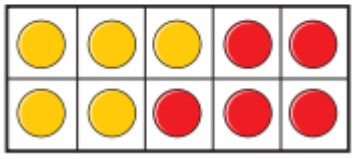

6 + 4 = 10

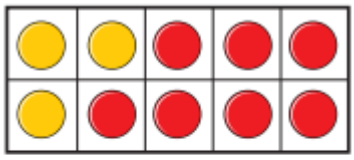

2 + 8 = 10

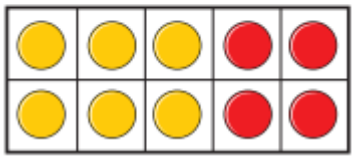

5 + 5 = 10

Complete the number sentences with the missing number.

4 + ___ = 10	3 + ___ = 10
10 = 2 + ___	___ + 9 = 10
6 + ___ = 10	___ + 5 = 10

KIRF Progress Check
Year 1
Spring Term 1

I can compare numbers to 10 using < > and =

Check 1	
Check 2	
Check 3	

Assess it!

/10

Complete the number sentences with < > or =

1 ◯ 4

6 ◯ six

7 ◯ 8

3 ◯ 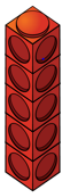

three ◯ one

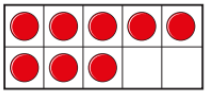 ◯ 6

nine ◯ 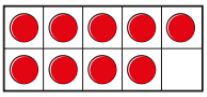

two ◯ 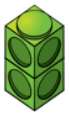

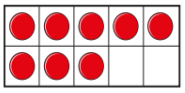 ◯ 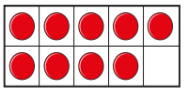

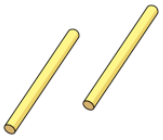 ◯ seven

KIRF Progress Check
Year 1
Spring Term 2

I can count in 2s and know doubles and halves to 10

Check 1	
Check 2	
Check 3	

Assess it!

/20

Count the groups of 2 and write the total amount.

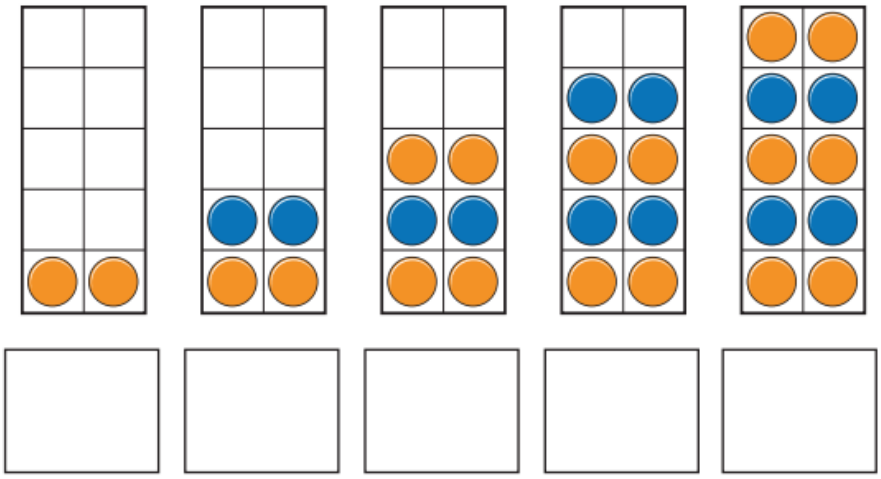

Circle 12 socks.

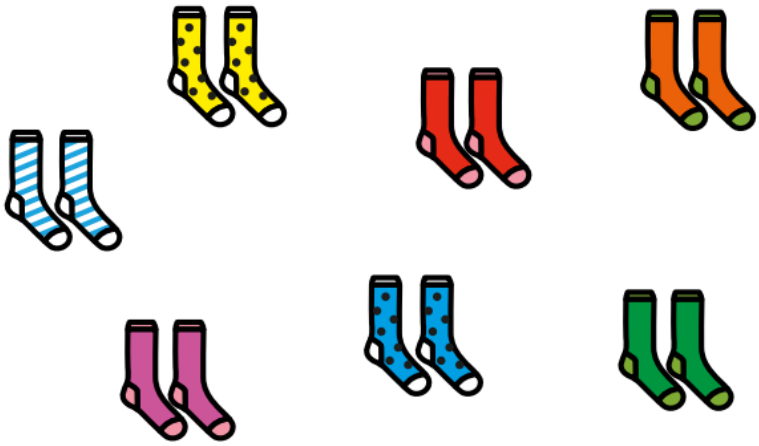

How many socks in total?

How many pairs of two socks?

Halve the numbers.	Double the numbers.
Half of 2 is ___	Double 2 is ___
Half of six is ___	Double 7 is ___
Half of 10 is ___	Double ten is ___
Half of eight is ___	Double 8 is ___
Half of four is ___	Double 6 is ___
Half of 12 is ___	Double three is ___

KIRF Progress Check
Year 1
Summer Term 1

I can make and talk about simple arrays

Check 1	
Check 2	
Check 3	

Assess it!

15

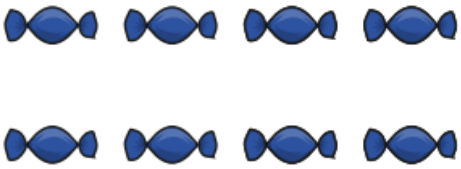

Circle each row of sweets.

There are ☐ rows.

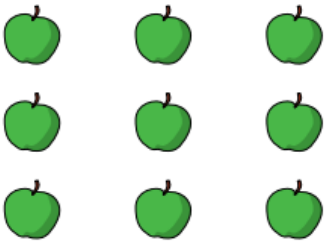

Circle each column of apples..

There are ☐ columns.

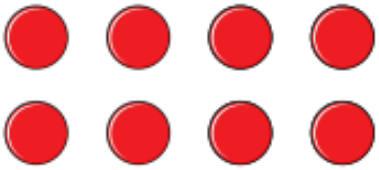

Look at this array and complete the sentences.

There are ___ counters in each row.

There are ___ rows.

There are ___ counters altogether.

There are ___ counters in each column.

There are ___ columns.

Make your own array using counters and draw it below.

Draw your array here.

There are ___ counters in each row.

There are ___ rows.

There are ___ counters altogether.

There are ___ counters in each column.

There are ___ columns.

KIRF Progress Check
Year 1
Summer Term 2

I can find ¼ and ½ of a quantity.

Check 1	
Check 2	
Check 3	

Assess it!

15

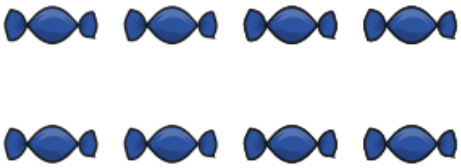

Circle ½ of the sweets.

Half of the sweets is ☐ sweets.

Split the shape in half.

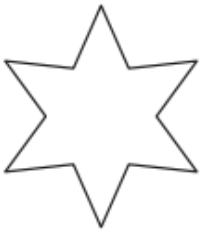

Colour ¼ of the shape.

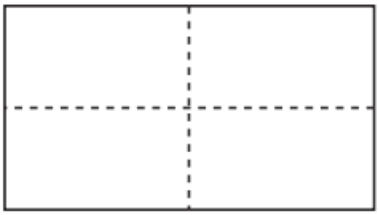

Circle a quarter of the doughnuts.

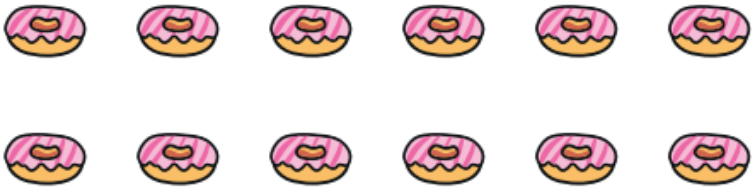

A quarter of 12 is ☐

Complete the sentences.

A half of 10 is ___

A half of 6 is ___

A half of eight is ___

A half of 4 is ___

A quarter of 4 is ___

A quarter of twelve is ___

A quarter of eight is ___

A quarter is six. The whole is ___

True or false? *Tick for true, cross for false.*

A half of 12 is three.